Математические задания по теме «Пасха». Выполнять можно в тетради, записав решение,ответ.

Запиши пример цифрами. Реши его и напиши ответ

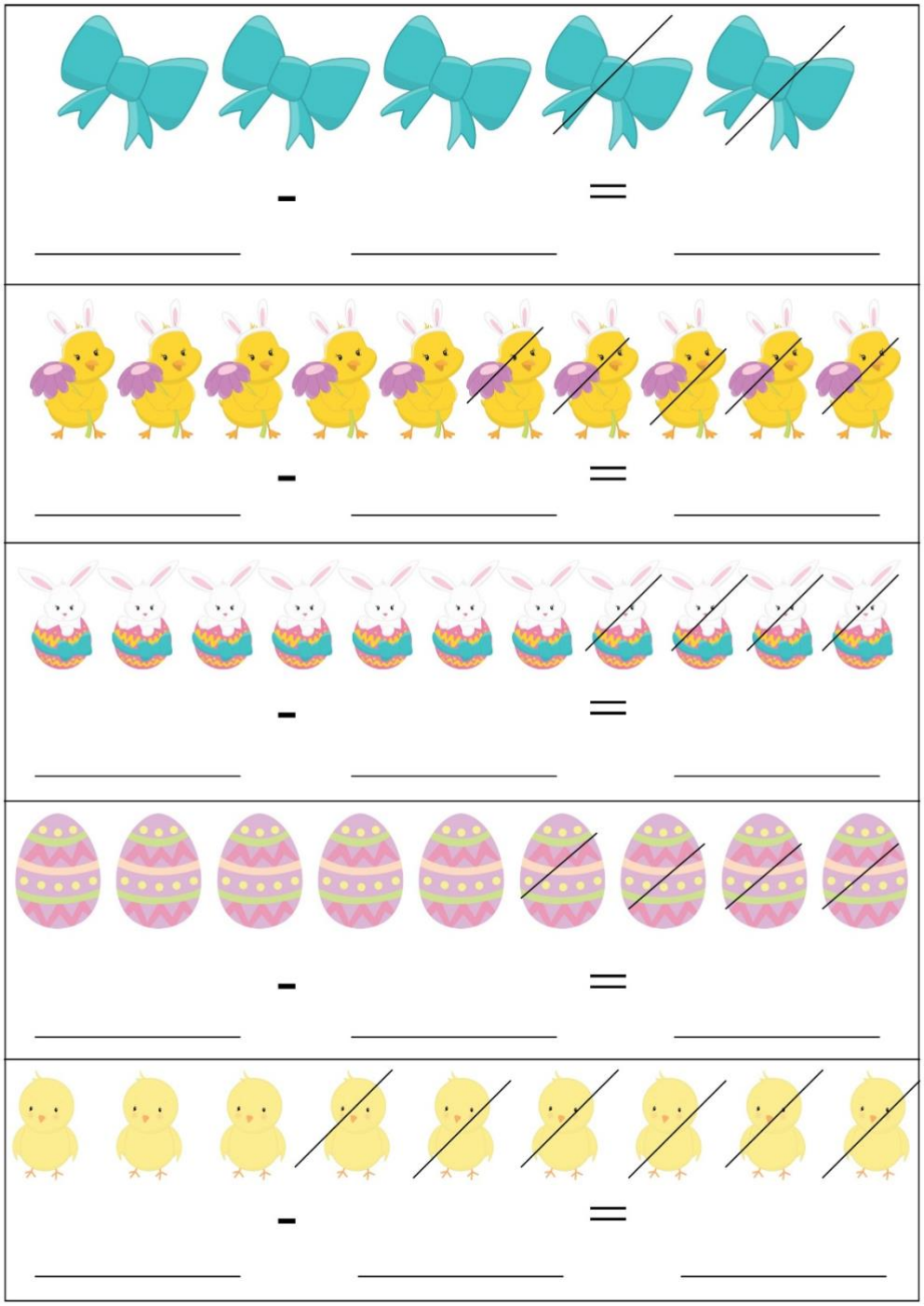

Запиши пример цифрами. Реши его и напиши ответ

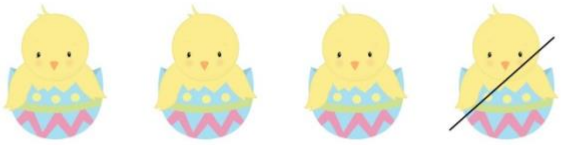

_____ - _____ = _____

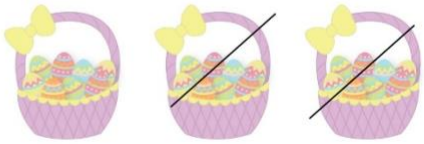

_____ - _____ = _____

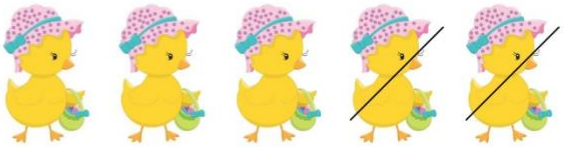

_____ - _____ = _____

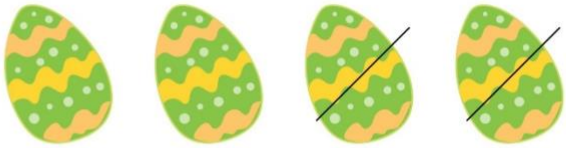

_____ - _____ = _____

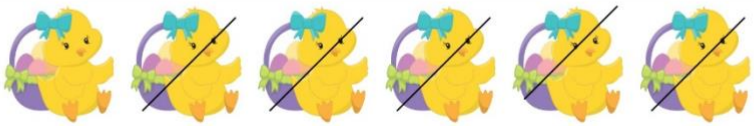

_____ - _____ = _____

Запиши пример цифрами. Реши его и напиши ответ

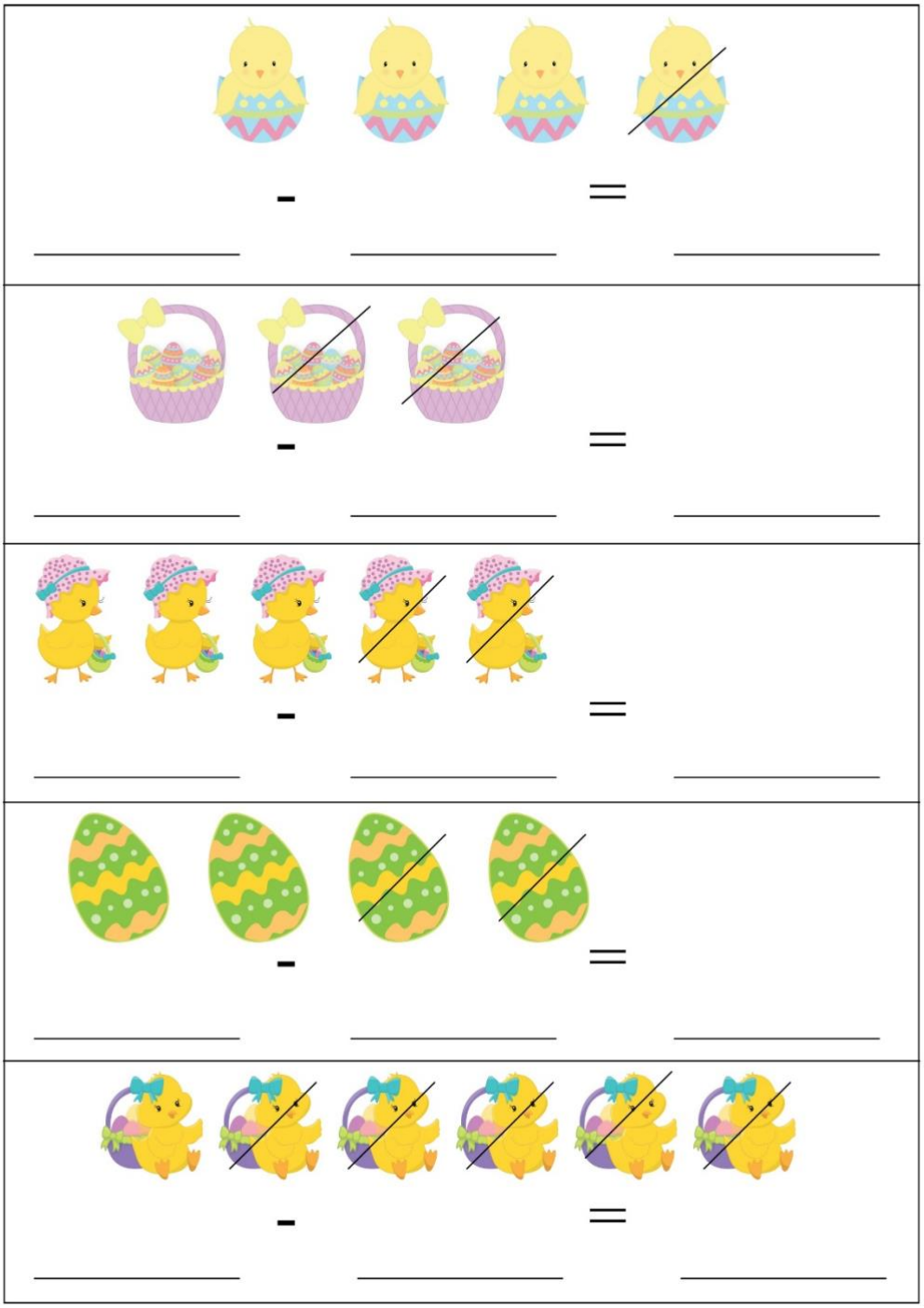

Запиши пример цифрами. Посчитай и напиши правильный ответ

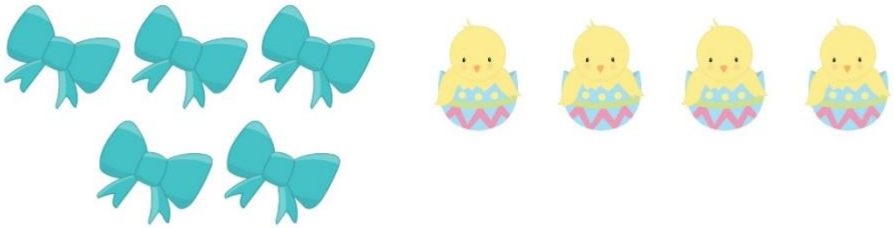

_____ + _____ = _____

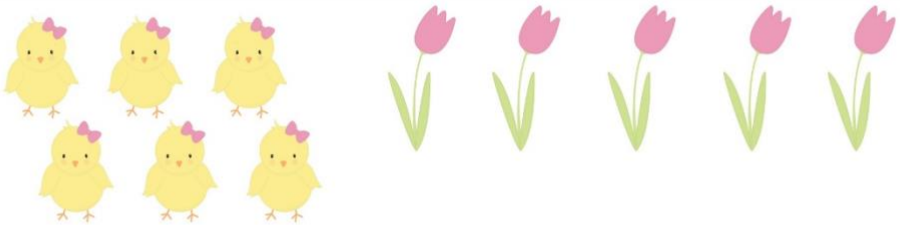

_____ + _____ = _____

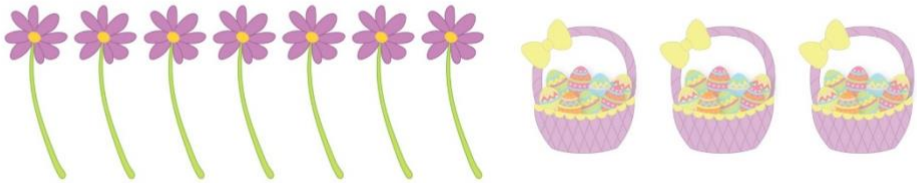

_____ + _____ = _____

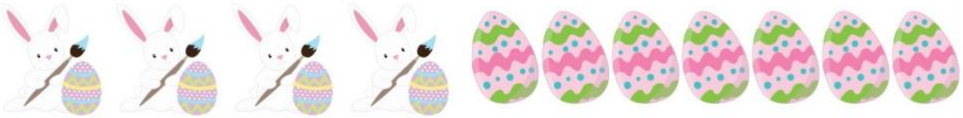

_____ + _____ = _____

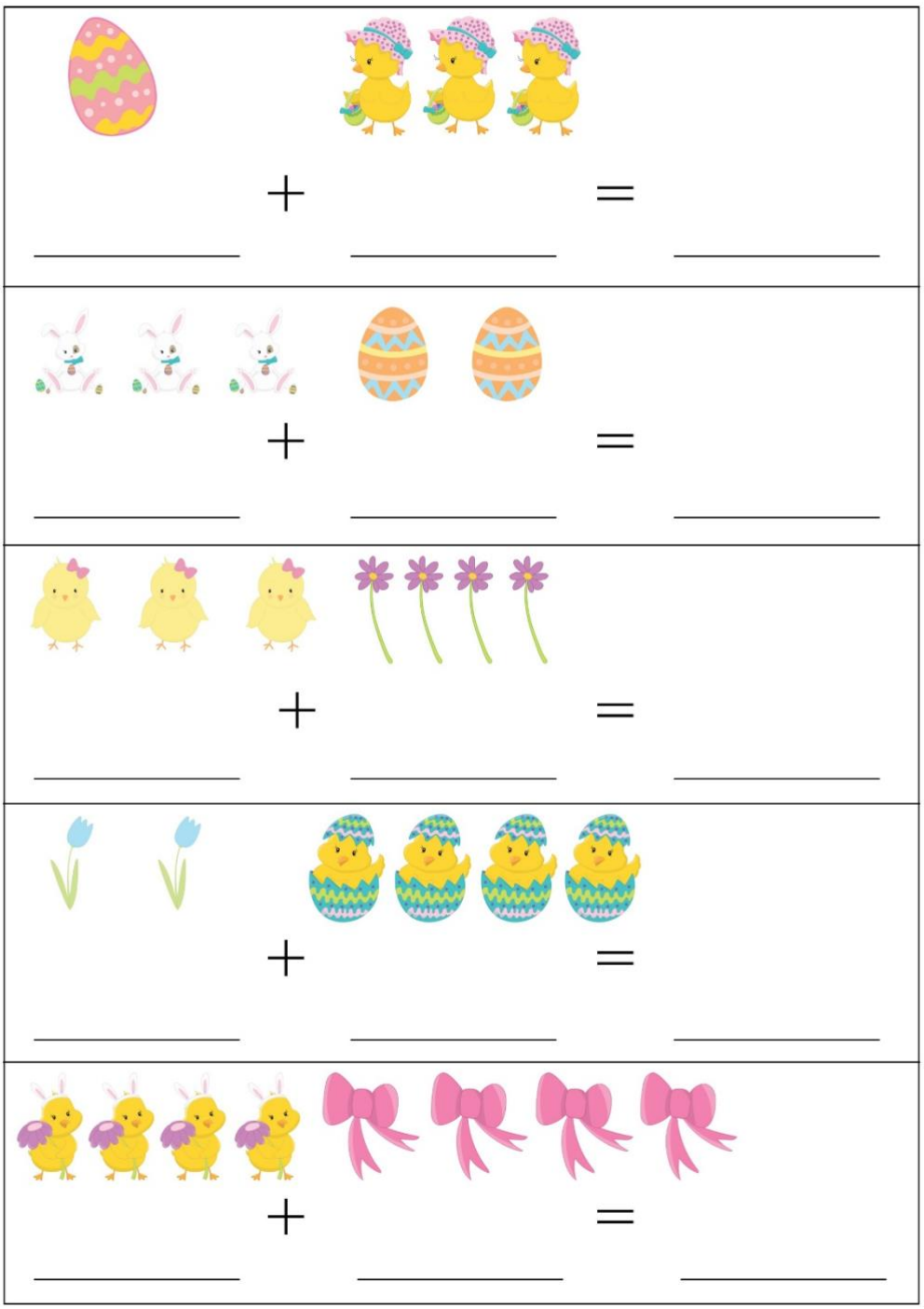

Запиши пример цифрами. Напиши правильный ответ

Посчитай и обведи правильный ответ

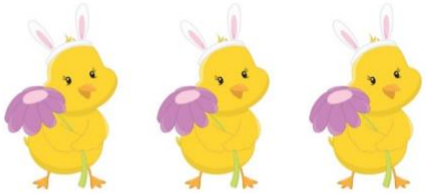	3 5 2 1
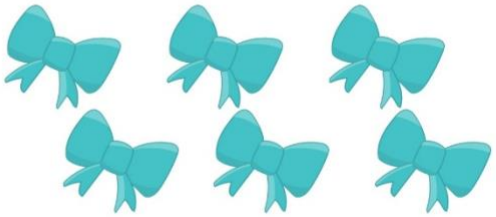	5 7 6 4
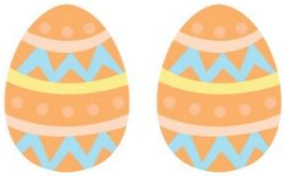	3 5 2 4
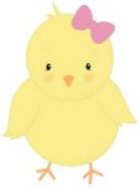	3 2 1 4
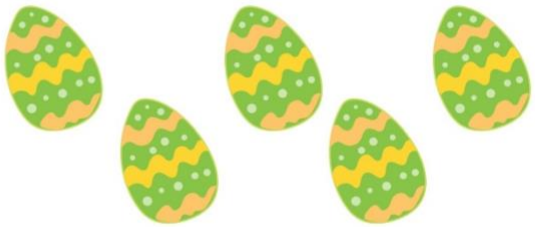	3 5 4 6
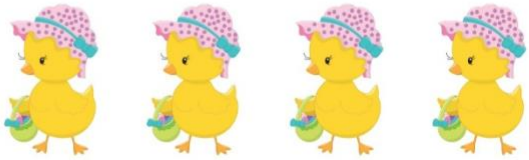	2 6 4 5

Посчитай и обведи правильный ответ

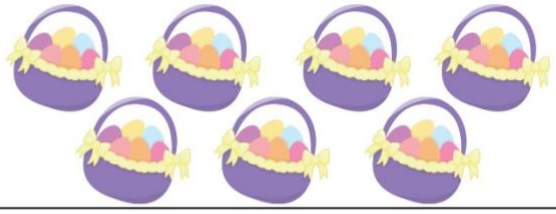	8 5 7 6
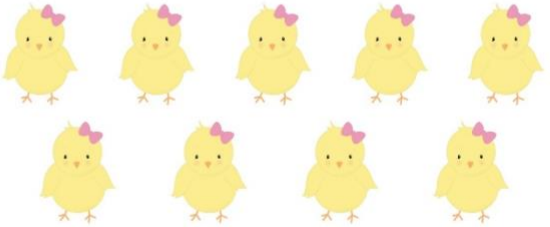	9 6 7 8
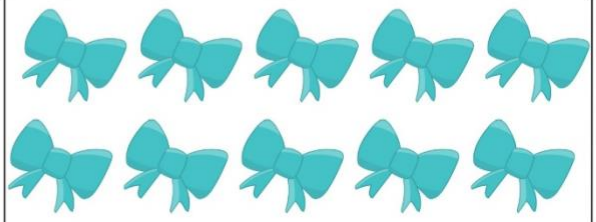	9 10 7 8
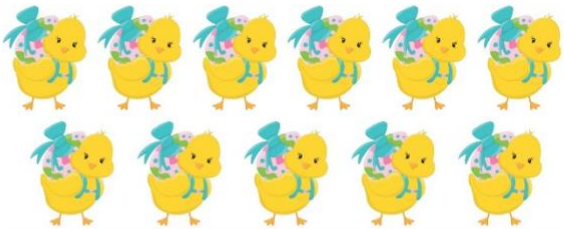	10 9 11 12
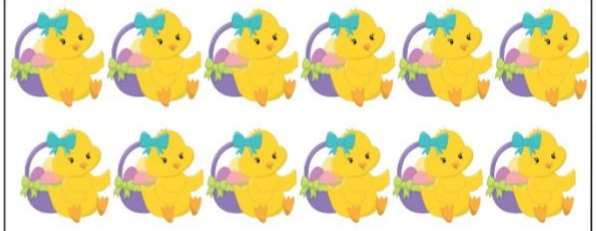	11 12 9 10
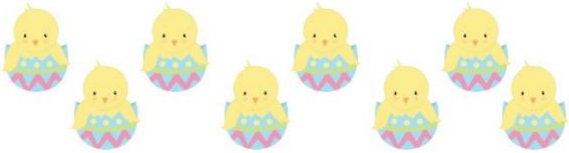	8 6 9 7

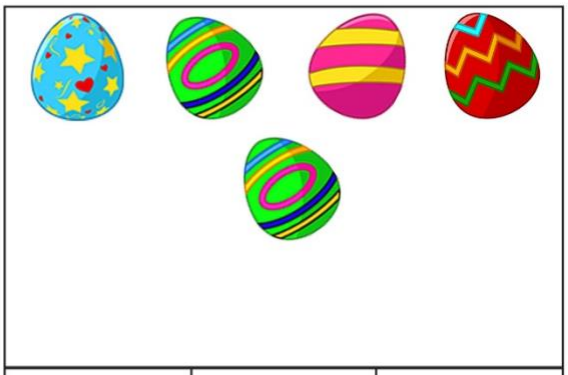

6	7	5

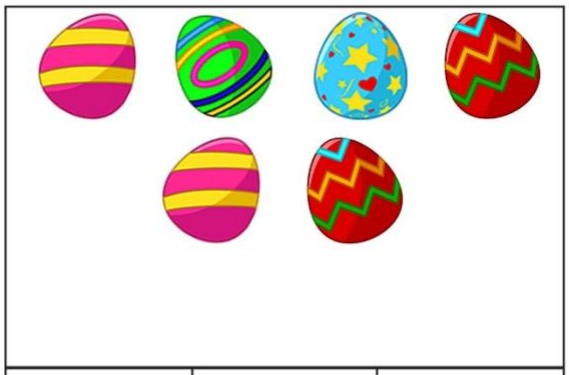

4	6	7

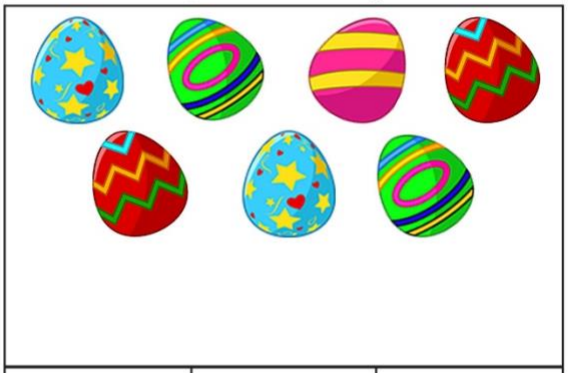

5	3	7

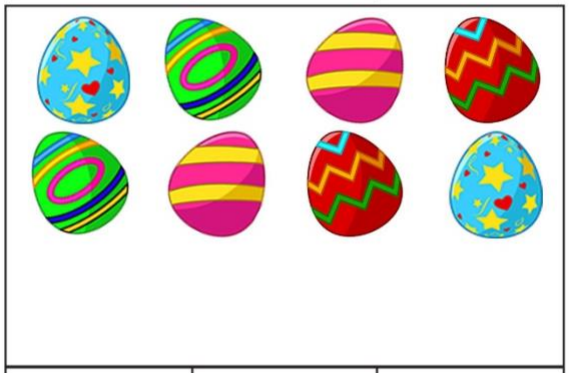

8	7	9

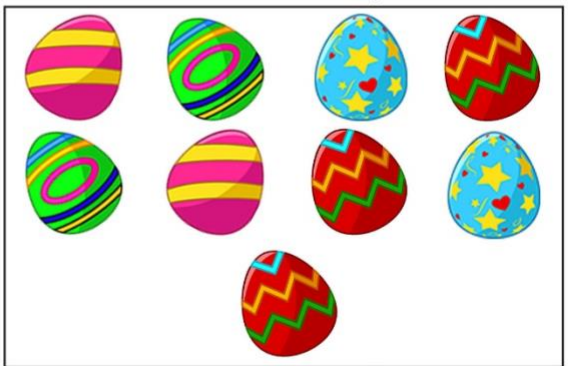

8	9	10

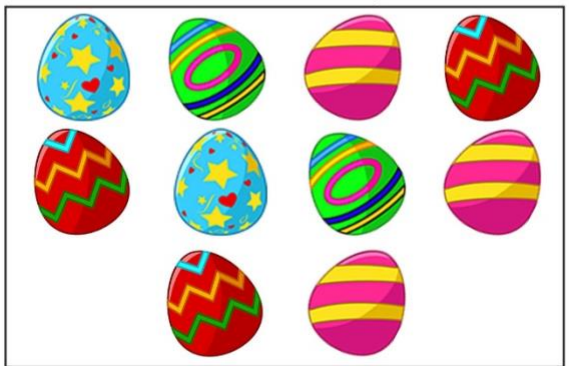

6	9	10

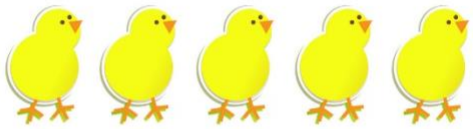	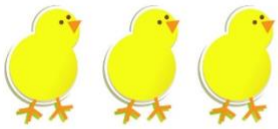
5 - 3 = _____	3 - 2 = _____
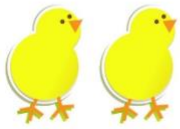	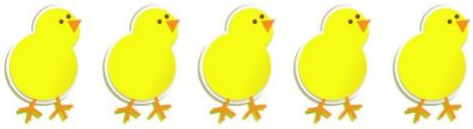
2 - 0 = _____	5 - 2 = _____
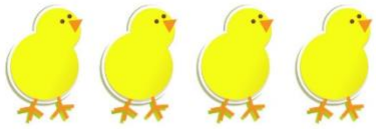	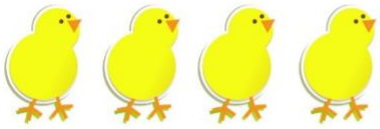
4 - 1 = _____	4 - 2 = _____
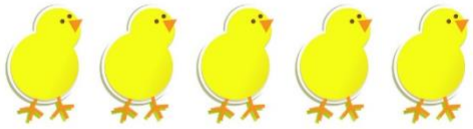	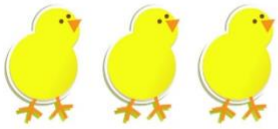
5 - 1 = _____	3 - 1 = _____

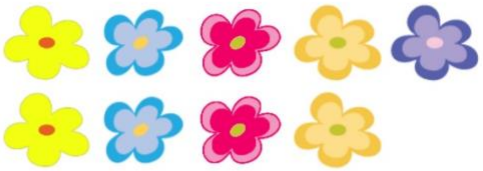

9 - 3 = _____

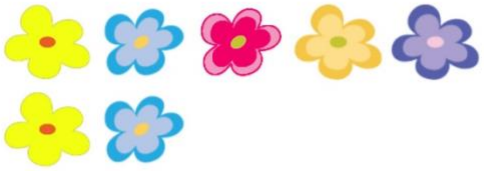

7 - 4 = _____

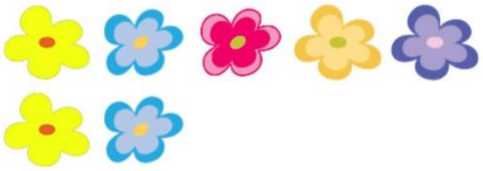

7 - 1 = _____

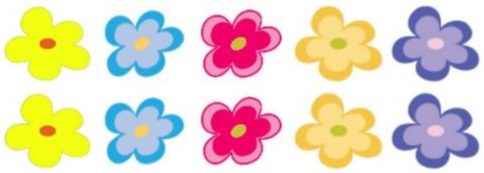

10 - 2 = _____

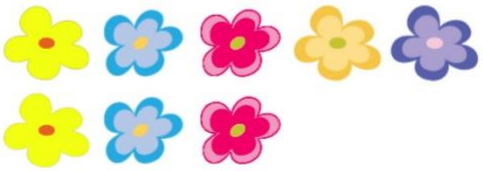

8 - 5 = _____

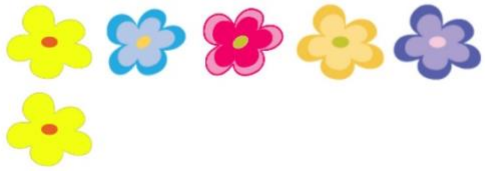

6 - 3 = _____

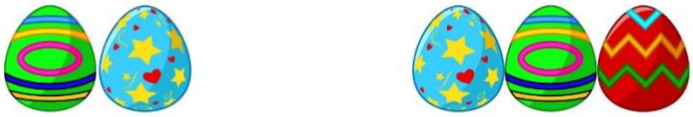			
2	+	3	=
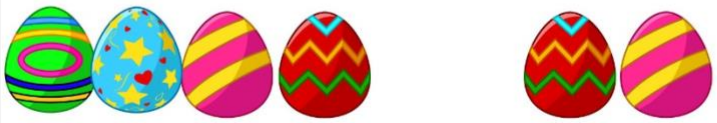			
4	+	2	=
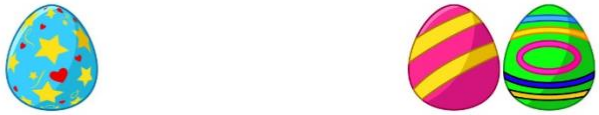			
1	+	2	=
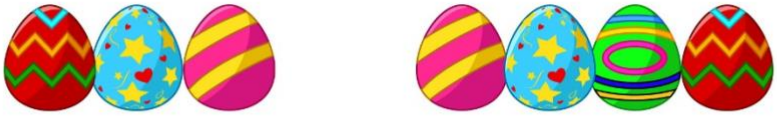			
3	+	4	=
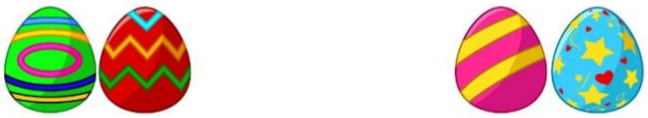			
2	+	2	=

Назови и обведи фигуры

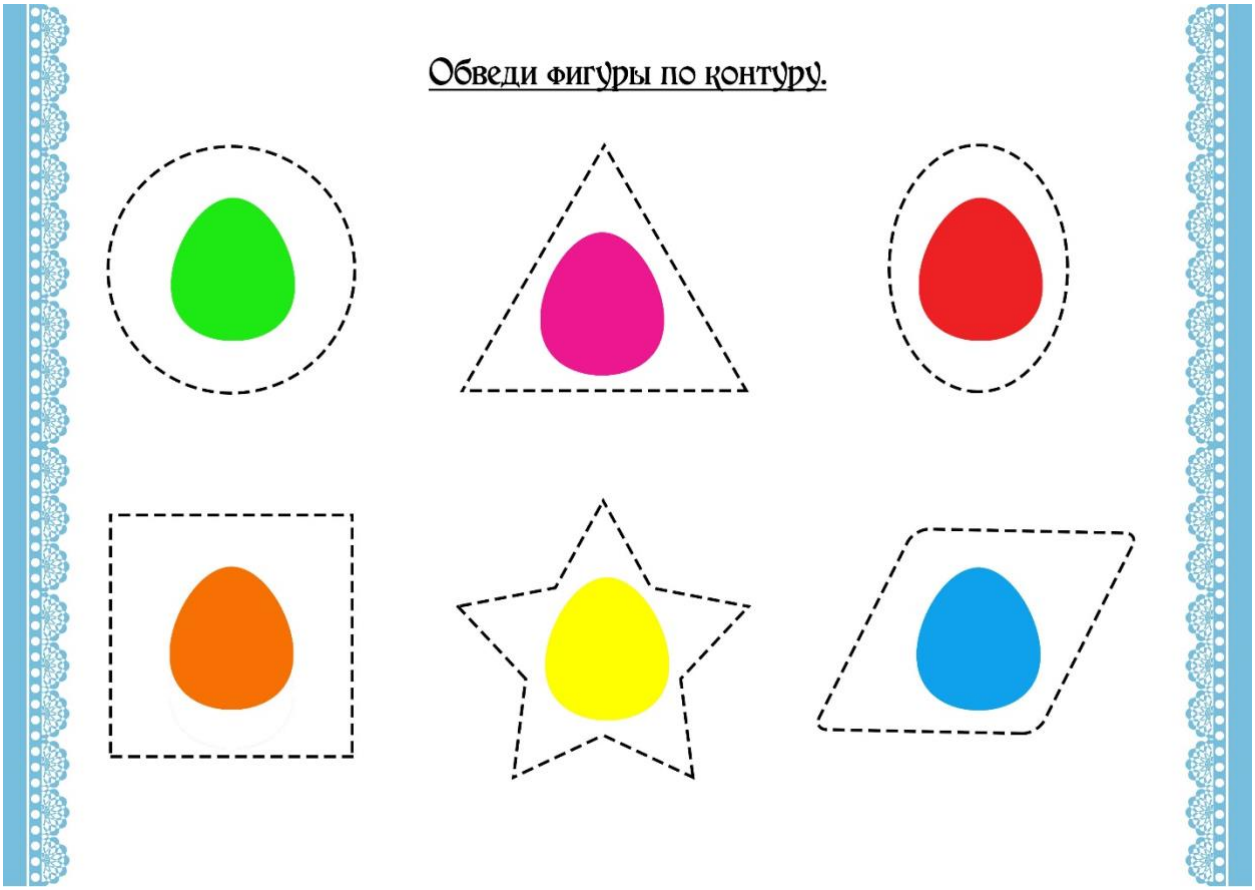

Украшение пасхального яйца.

Используя карандаши, мелки или фломастеры нужно обвести узор по пунктирным линиям и украсить пасхальное яйцо.

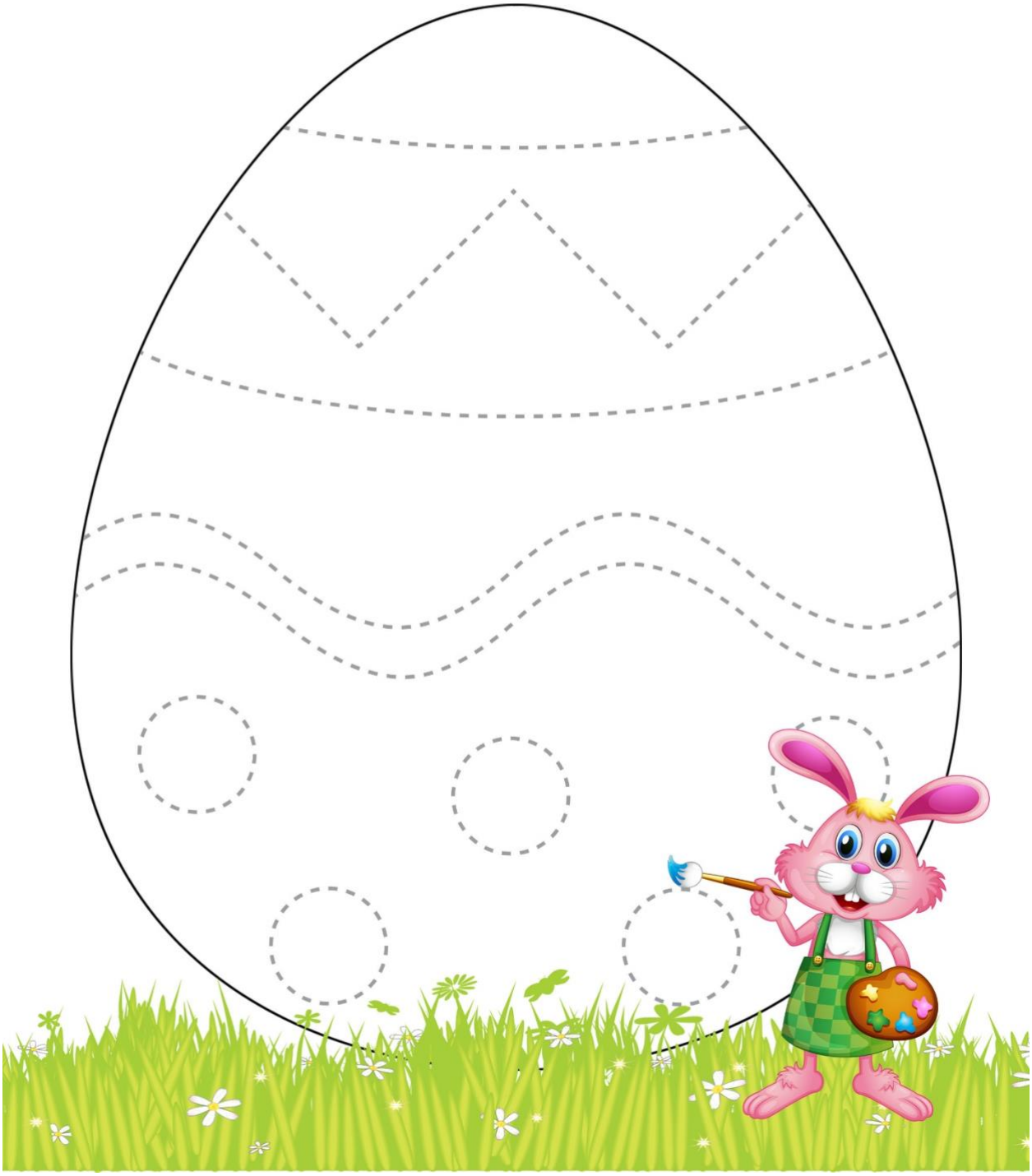

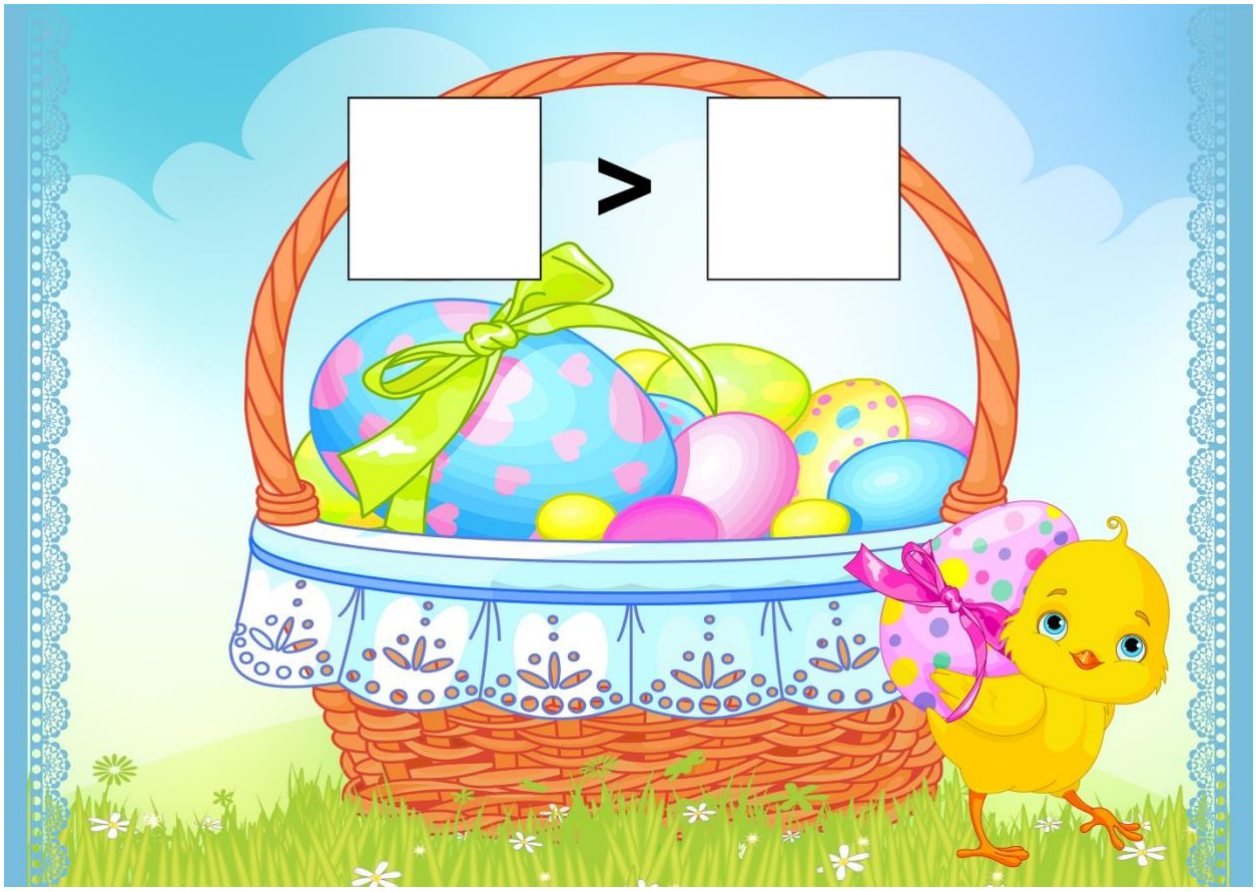

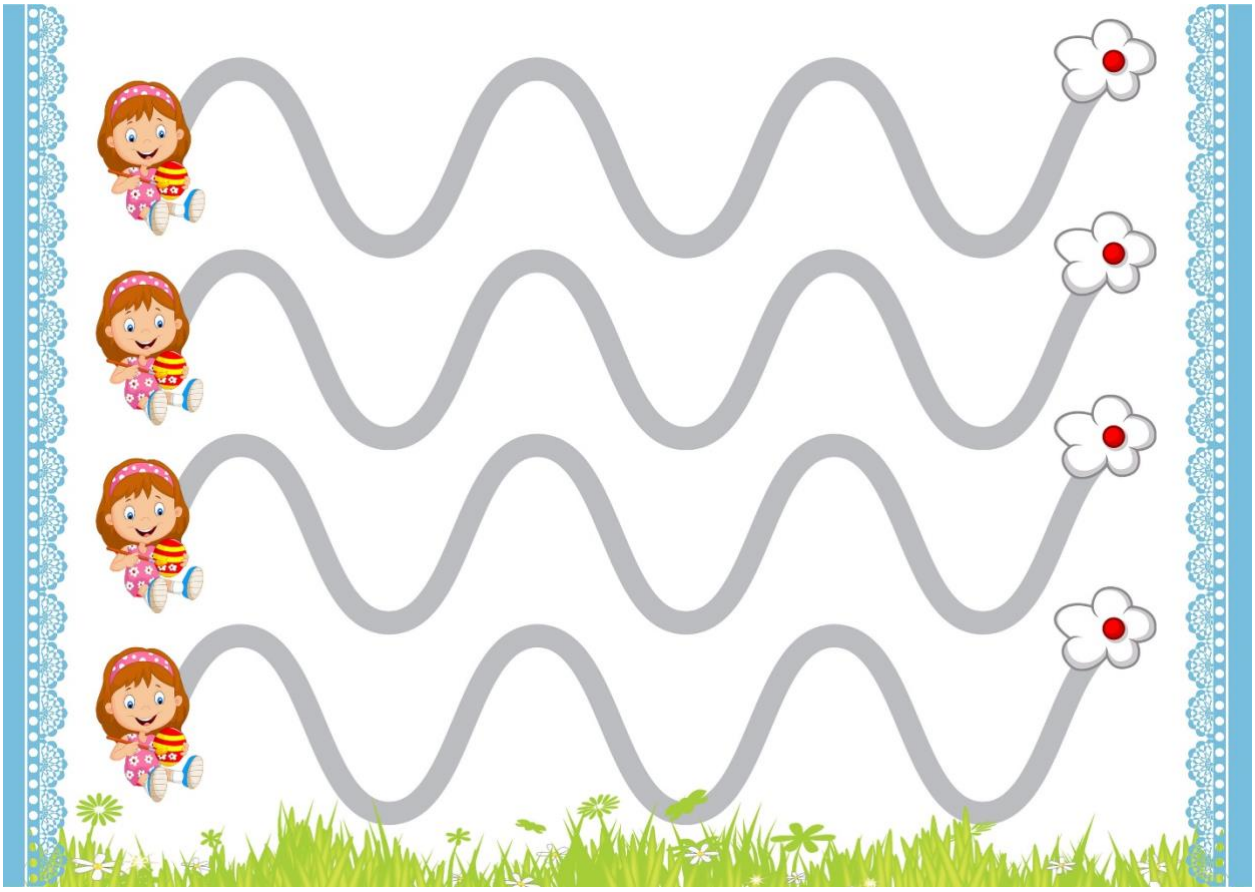

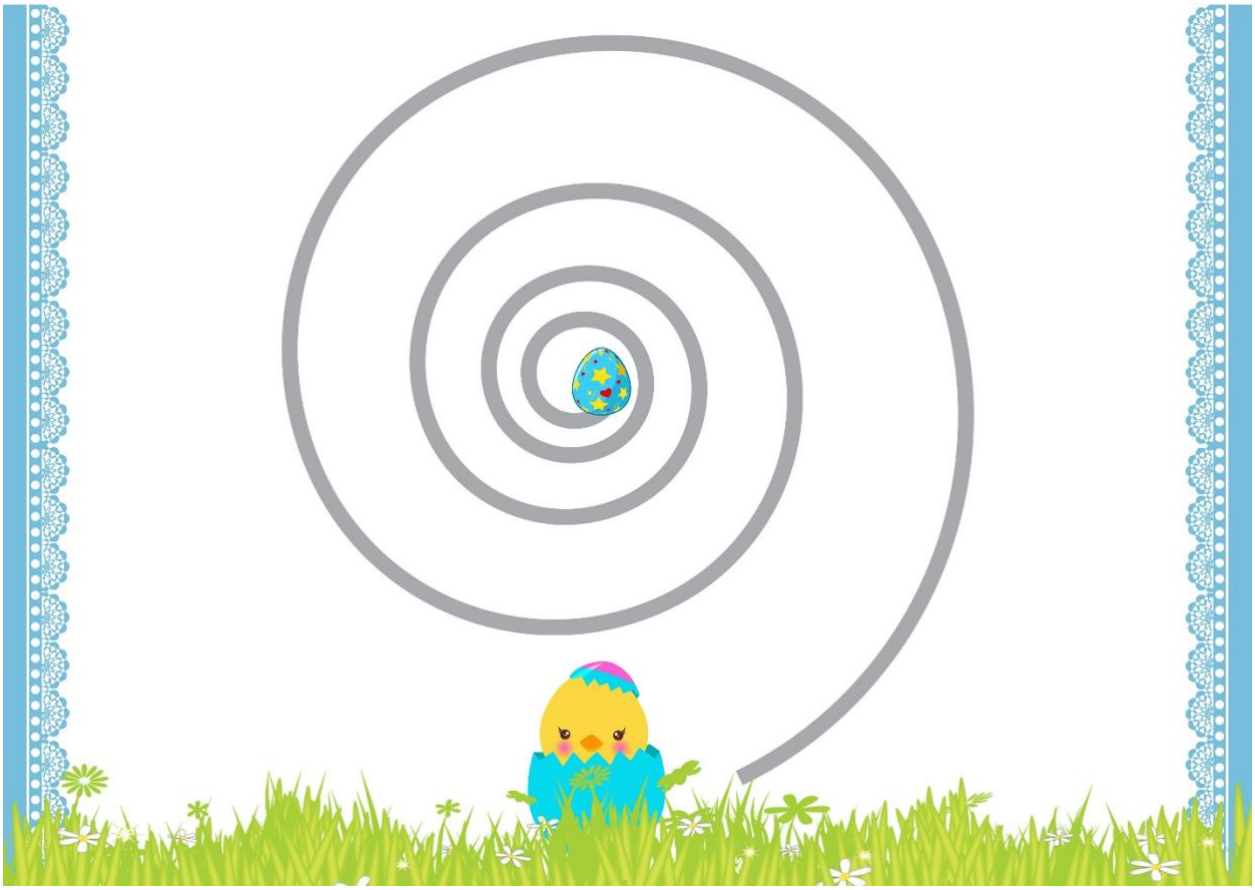

Напиши отсутствующие цифры

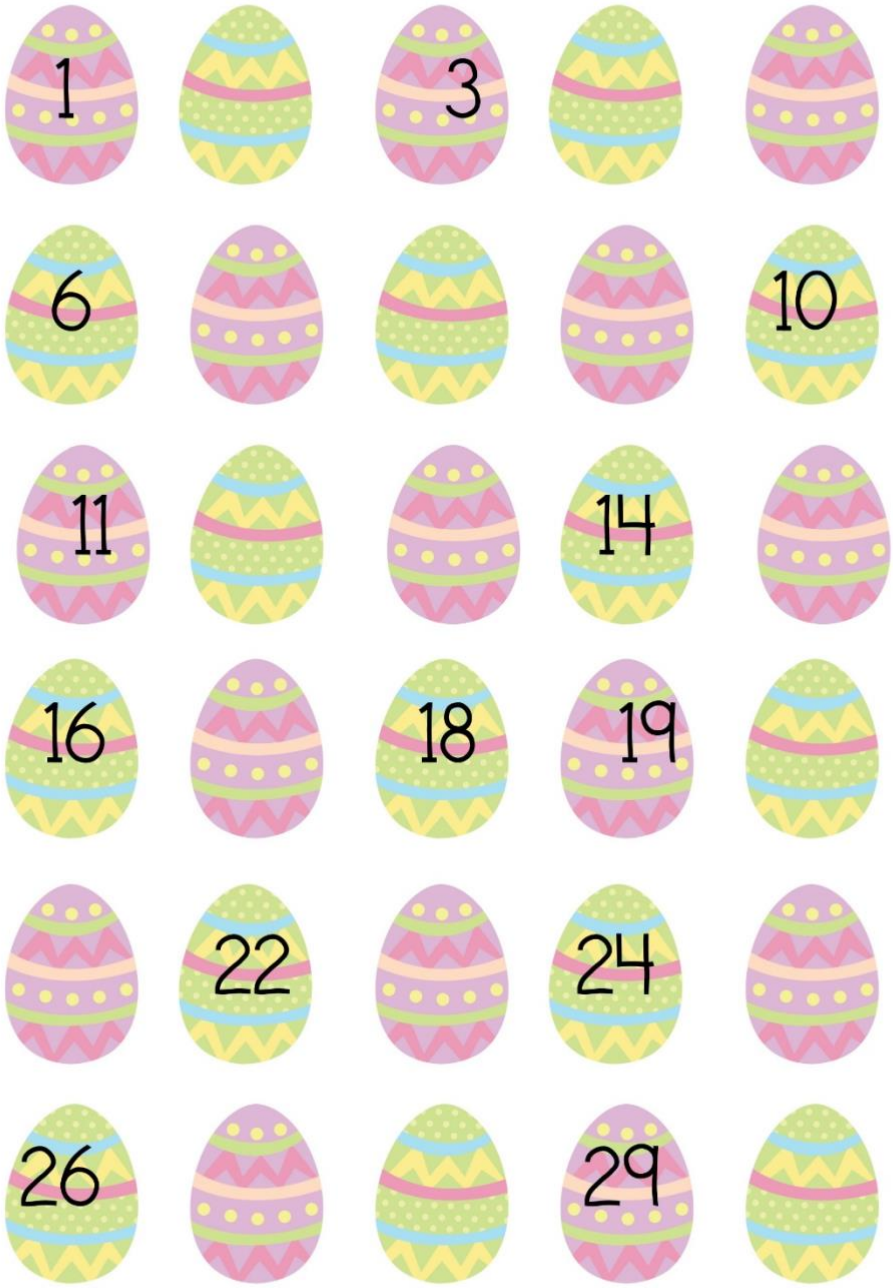